Student Name: _____ Obtain Marks: _____

Subtract and Draw

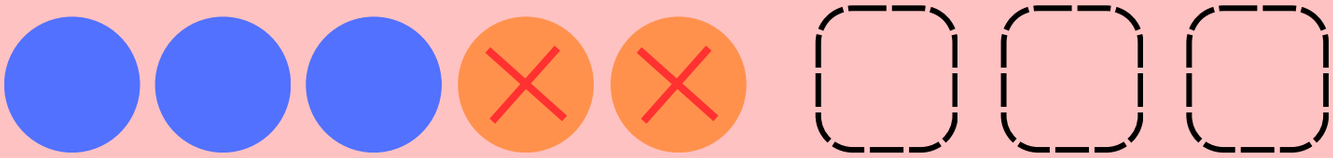

Instruction: Count what is left. Draw the remaining objects in the box.

5 - 2 = ____

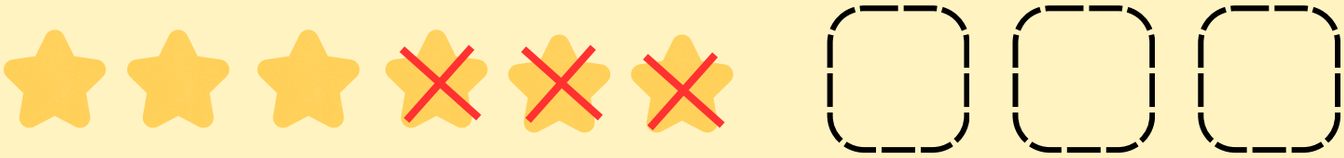

6 - 3 = ____

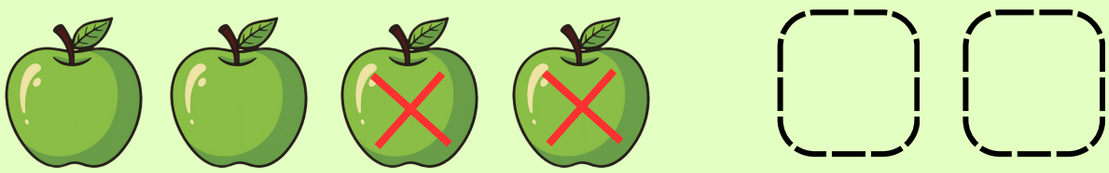

4 - 2 = ____

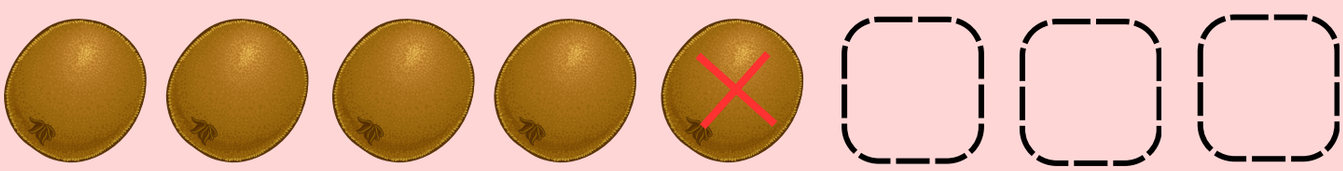

5 - 1 = ____